Name:_____ Date:_____

Thousands, Hundreds, Tens, & Ones

1.

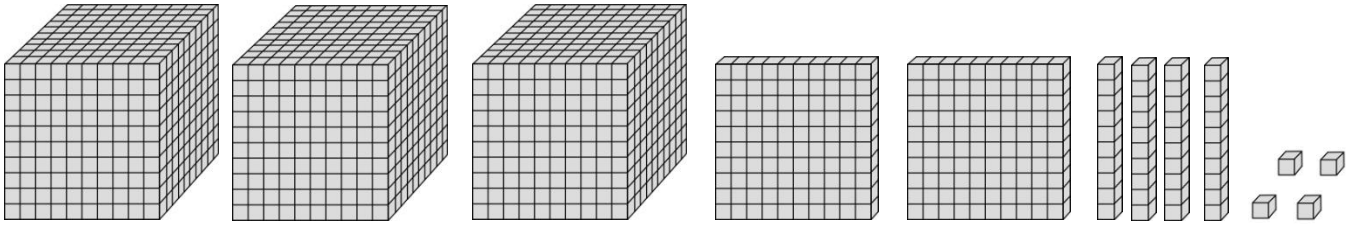

_____ Thousands + _____ Hundreds + _____ Tens + ____ Ones = _____

2.

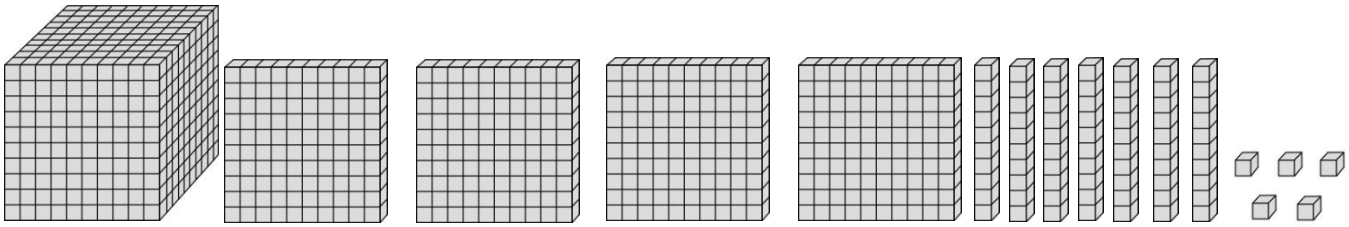

_____ Thousand + _____ Hundreds + _____ Tens + ____ Ones = _____

3.

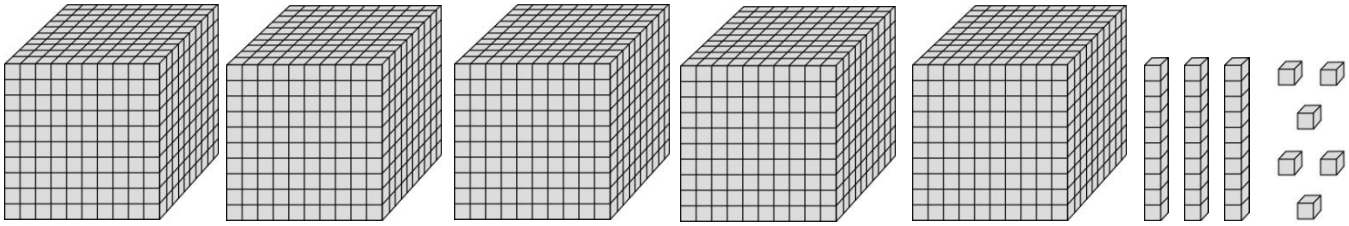

_____ Thousands + _____ Hundreds + _____ Tens + ____ Ones = _____

4.

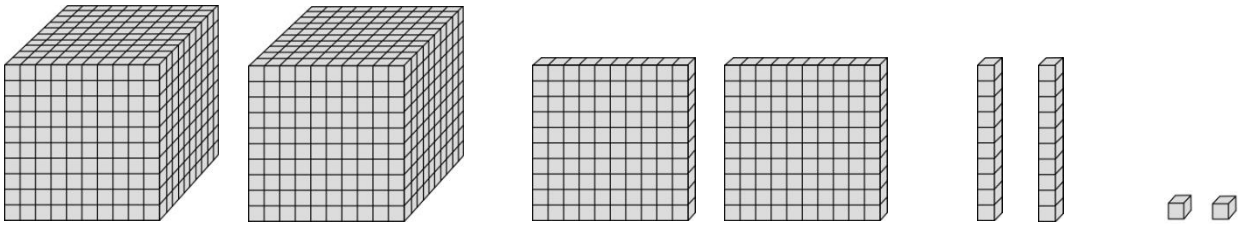

_____ Thousands + _____ Hundreds + _____ Tens + ____ Ones = _____

Copyright 2012; May be copied and printed for classroom and home use. Thousands Place (Sheet1)
Mr. Martini's Classroom at http://www.thegreatmartinicompany.com

Answer Key

Thousands, Hundreds, Tens, & Ones

1.

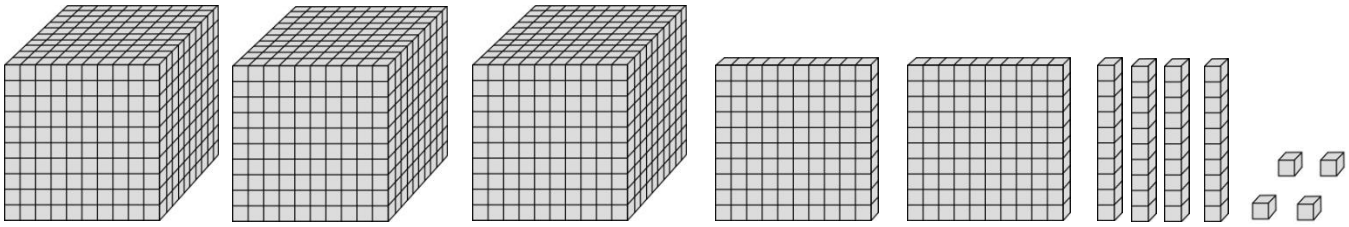

__3__ Thousands + __2__ Hundreds + __4__ Tens + __4__ Ones = __3,244__

2.

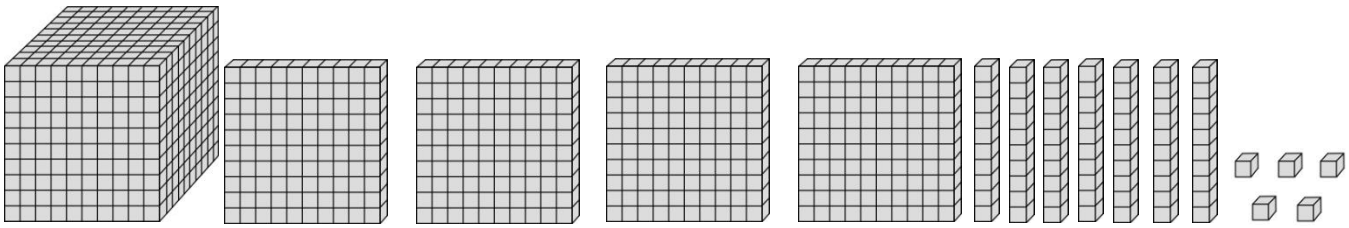

__1__ Thousand + __4__ Hundreds + __7__ Tens + __5__ Ones = __1,475__

3.

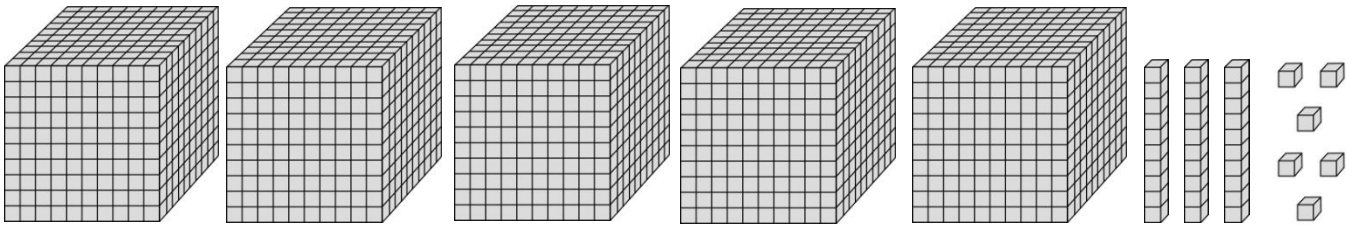

__5__ Thousands + __0__ Hundreds + __3__ Tens + __6__ Ones = __5,036__

4.

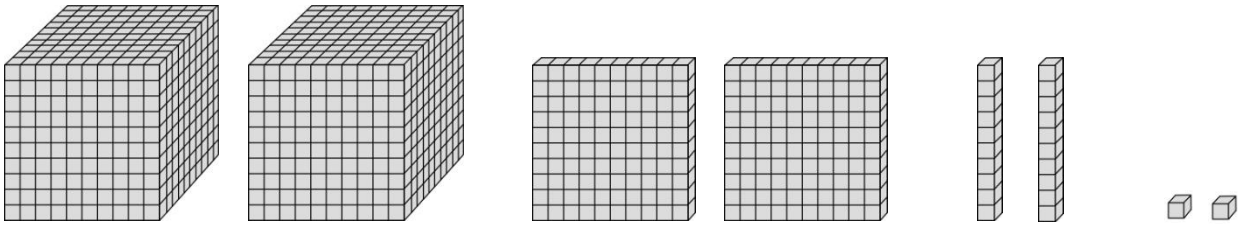

__2__ Thousands + __2__ Hundreds + __2__ Tens + __2__ Ones = __2,222__

Copyright 2012; May be copied and printed for classroom and home use. Thousands Place (Sheet1)
Mr. Martini's Classroom at http://www.thegreatmartinicompany.com