Name: _____ Date: _____

# Identify and Reduce Fractions

Complete the fractions for the shaded part of each figure.

| | | As shown | Lowest Terms |
|---|---|---|---|
| 1. | 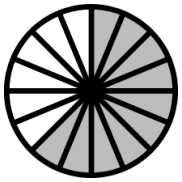 | ___ | ___ |
| 2. | 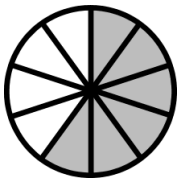 | ___ | ___ |
| 3. | 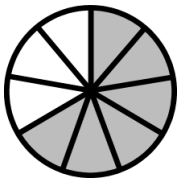 | ___ | ___ |
| 4. | 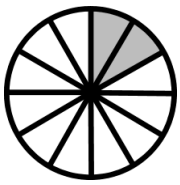 | ___ | ___ |
| 5. | 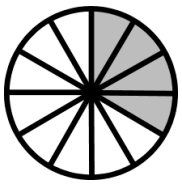 | ___ | ___ |

Copyright 2012; May be copied and printed for classroom and home use. Id-Reduce Frac (Sheet4) 5
Mr. Martini's Classroom at http://www.thegreatmartinicompany.com

Answer Key

# Identify Fractions

Complete the fractions for the shaded part of each figure.

| | | As shown | Lowest Terms |
|---|---|---|---|
| 1. | 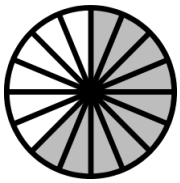 | $\frac{10}{16}$ | $\frac{5}{8}$ |
| 2. | 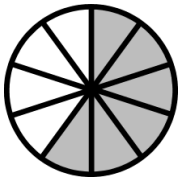 | $\frac{6}{10}$ | $\frac{3}{5}$ |
| 3. | 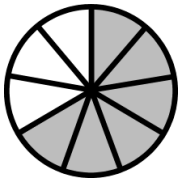 | $\frac{6}{9}$ | $\frac{2}{3}$ |
| 4. | 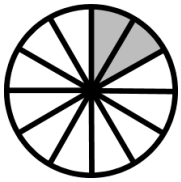 | $\frac{2}{12}$ | $\frac{1}{6}$ |
| 5. | 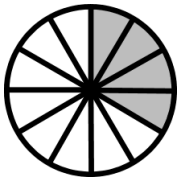 | $\frac{4}{12}$ | $\frac{1}{3}$ |

Copyright 2012; May be copied and printed for classroom and home use. Id-Reduce Frac (Sheet4) 5
Mr. Martini's Classroom at http://www.thegreatmartinicompany.com