Name: _____ Date: _____

Identify and Reduce Fractions

Complete the fractions for the shaded part of each figure.

		As shown	Lowest Terms
1.	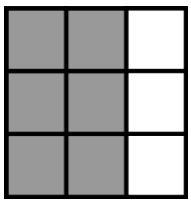	___	___
2.	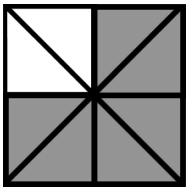	___	___
3.	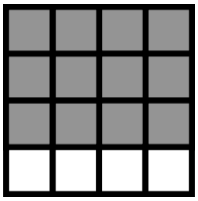	___	___
4.	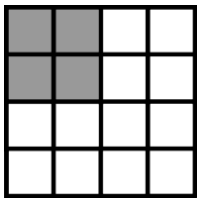	___	___
5.	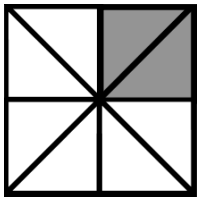	___	___

Copyright 2012; May be copied and printed for classroom and home use. Id-Reduce Frac (Sheet3) 5
Mr. Martini's Classroom at http://www.thegreatmartinicompany.com

Answer Key

Identify Fractions

Complete the fractions for the shaded part of each figure.

		As shown	Lowest Terms
1.	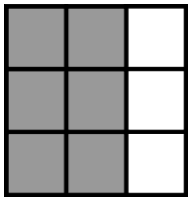	$\frac{6}{9}$	$\frac{2}{3}$
2.	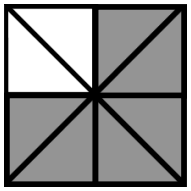	$\frac{6}{8}$	$\frac{3}{4}$
3.	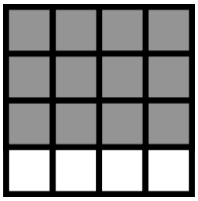	$\frac{12}{16}$	$\frac{3}{4}$
4.	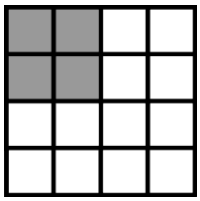	$\frac{4}{16}$	$\frac{1}{4}$
5.	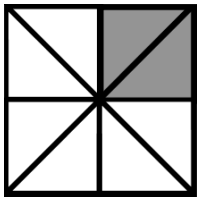	$\frac{2}{8}$	$\frac{1}{4}$

Copyright 2012; May be copied and printed for classroom and home use. Id-Reduce Frac (Sheet3) 5
Mr. Martini's Classroom at http://www.thegreatmartinicompany.com