Name: _____ Date: _____

Identify Fractions

Complete the fraction for the shaded part of each figure.

1.

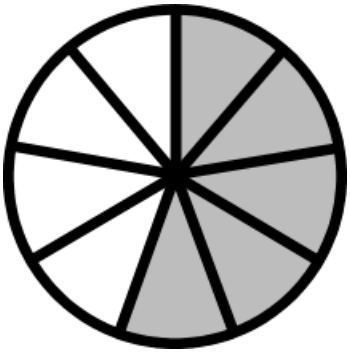

$\frac{\quad}{\quad}$

2.

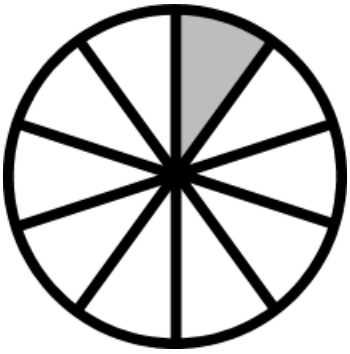

$\frac{\quad}{\quad}$

3.

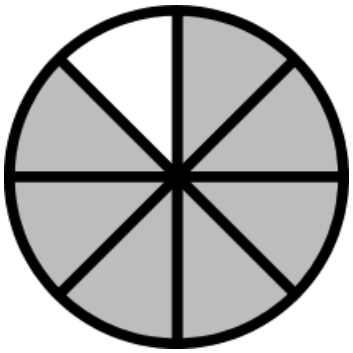

$\frac{\quad}{\quad}$

Copyright 2012; May be copied and printed for classroom and home use. Id Frac (Sheet6) 3
Mr. Martini's Classroom at http://www.thegreatmartinicompany.com

Answer Key

Identify Fractions

Complete the fraction for the shaded part of each figure.

1. 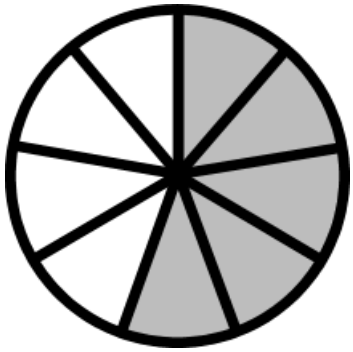

$$\frac{5}{9}$$

2. 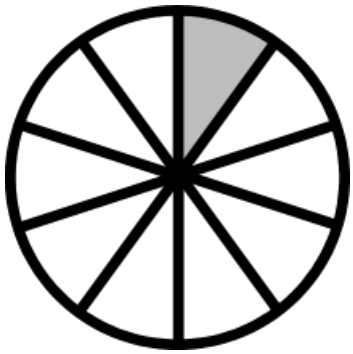

$$\frac{1}{10}$$

3. 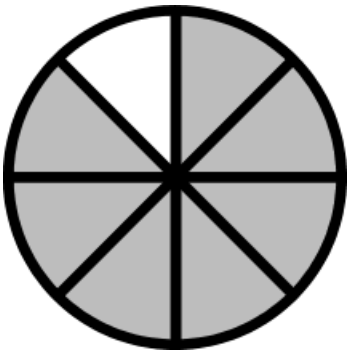

$$\frac{7}{8}$$

Copyright 2012; May be copied and printed for classroom and home use. Id Frac (Sheet6) 3
Mr. Martini's Classroom at http://www.thegreatmartinicompany.com