Name: _____ Date: _____

Identify Fractions

Complete the fraction for the shaded part of each figure.

1.

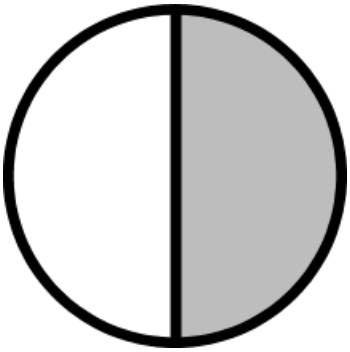

$\frac{\quad}{2}$

2.

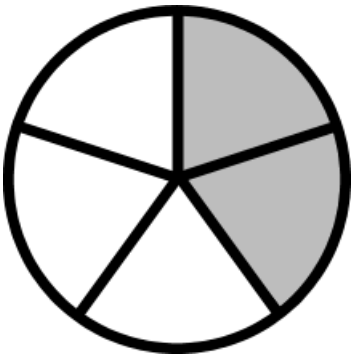

$\frac{2}{\quad}$

3.

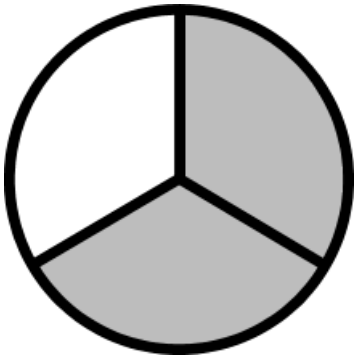

$\frac{\quad}{3}$

Copyright 2012; May be copied and printed for classroom and home use. Id Frac (Sheet2) 3
Mr. Martini's Classroom at http://www.thegreatmartinicompany.com

Answer Key

Identify Fractions

Complete the fraction for the shaded part of each figure.

1. 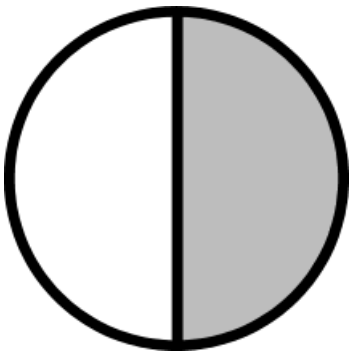

$$\frac{1}{2}$$

2. 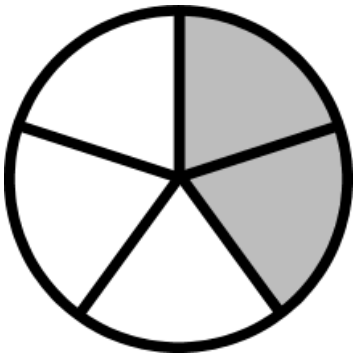

$$\frac{2}{5}$$

3. 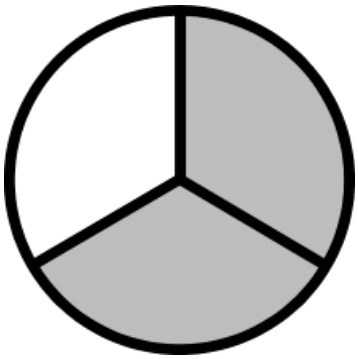

$$\frac{2}{3}$$

Copyright 2012; May be copied and printed for classroom and home use.
Mr. Martini's Classroom at http://www.thegreatmartinicompany.com