Name: _____ Date: _____

Identify Fractions

Complete the fraction for the shaded part of each figure.

1. 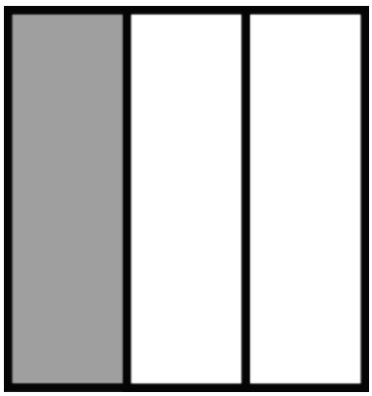

$\frac{\quad}{3}$

2. 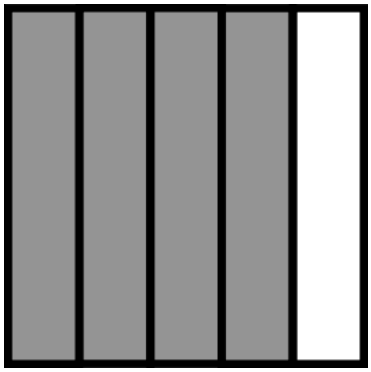

$\frac{4}{\quad}$

3. 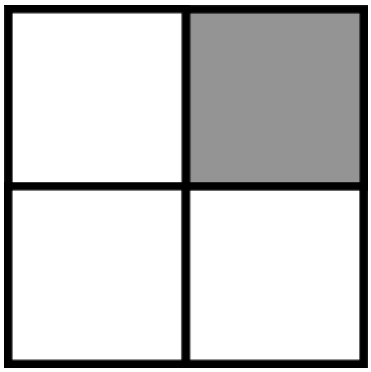

$\frac{\quad}{4}$

Copyright 2012; May be copied and printed for classroom and home use. Id Frac (Sheet1) 3
Mr. Martini's Classroom at http://www.thegreatmartinicompany.com

Answer Key

Identify Fractions

Complete the fraction for the shaded part of each figure.

1. 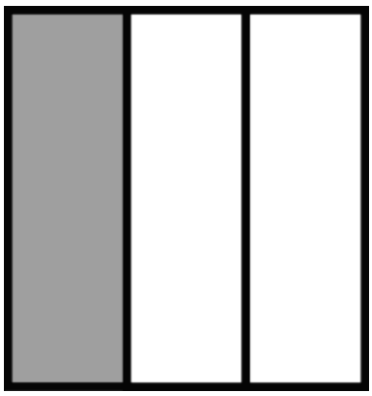

$$\frac{1}{3}$$

2. 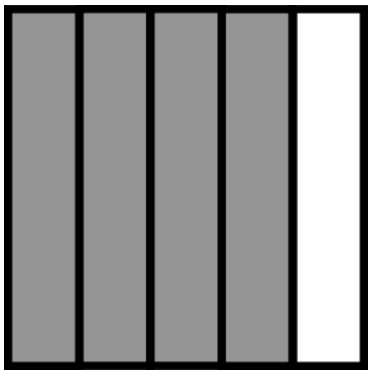

$$\frac{4}{5}$$

3. 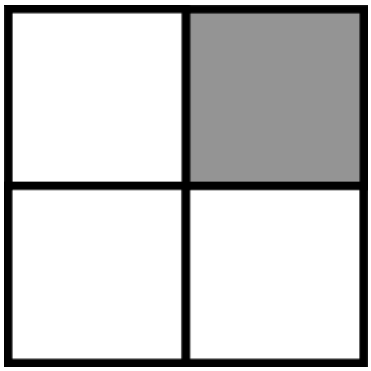

$$\frac{1}{4}$$

Copyright 2012; May be copied and printed for classroom and home use. Id Frac (Sheet1) 3
Mr. Martini's Classroom at http://www.thegreatmartinicompany.com